SILICA
YOUR DESIGN CAREER GUIDE

Trans & Auto Design

NID PGDPD Test No. 1

Student Name _____

Centre _____

Date _____

PART A – 40 MARKS

PART B- 60 MARKS

Total Marks – 100

Duration 3 hrs

PART A

Question 1 **10 Marks**

Identify the objects in following figures:

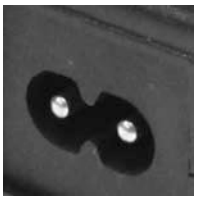

_____

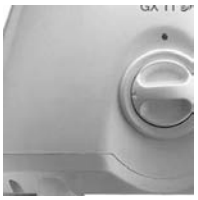

_____

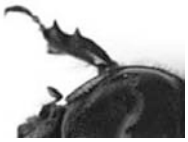

_____

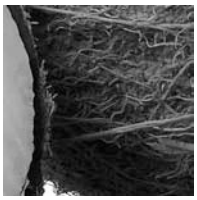

_____

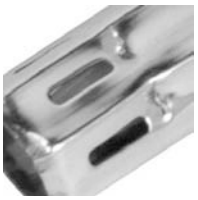

_____

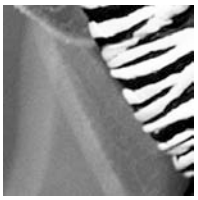

_____

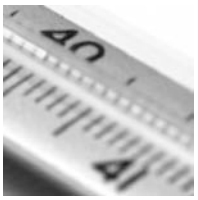

_____

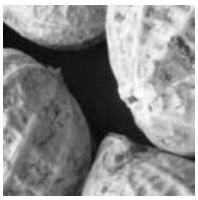

_____

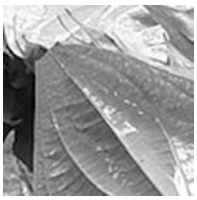

_____

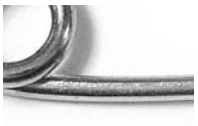

_____

Question 2 **10 Marks**

A) Using Colour Scheme. Represent the following words –

Victory	Anger	Peace	Active

Question 3 **10 Marks**

A) Which is your favourite film and why do you like it? Describe it in 100 words

B) Complete the following story (in 100 words)

Wind was blowing

C) Write a conversation between

Barber:

_____

_____

Man:

_____

_____

Barber:

_____

_____

Man:

_____

_____

Barber:

_____

_____

Man:

_____

_____

Barber:

_____

_____

Question 4 **10 Marks**

A) Use Geometrical shapes only to represent the following

Market	Profit	Loss	Money

PART B

Question 1 **10 Marks**

Make Body Graphics for Sports car using any two of the following motifs.

Leaf	Bee	Tiger	Bird	Parrot	Snail

Question 2 **15 Marks**

Make 3 different designs of tyres that can run easily in desert, marshy place and terrain respectively. Add any notes as required.

Question 3

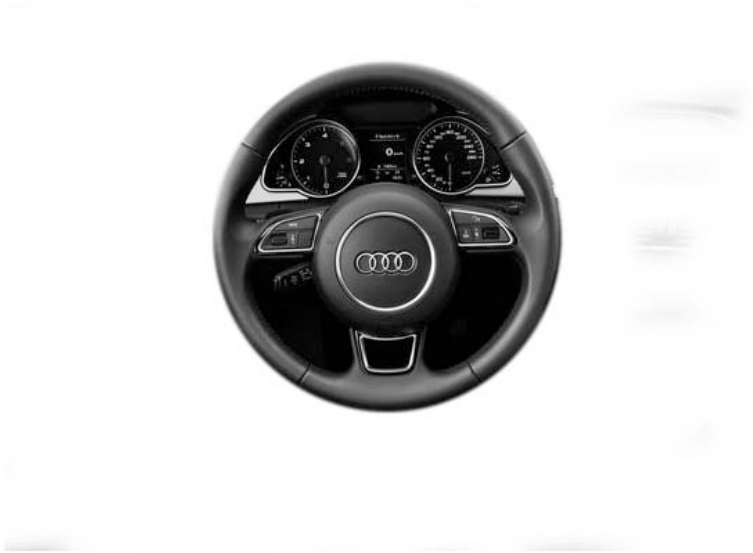

15 Marks

Complete the following drawing. Add notes to explain your design.

Question 4 **20 Marks**

India is celebrating world Environment Day. The government has decided to organize a car rally, which runs on solar power. Design a car that runs on solar power. Add notes to explain your concept.